Name _____ Date _____

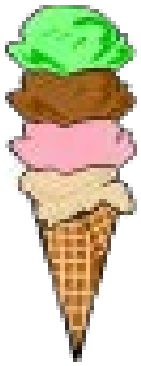

Tyler bought a cone with 4 scoops. He ate 1 scoop. Cross out 1 scoop. How many scoops were left?

4 - 1 = ☐

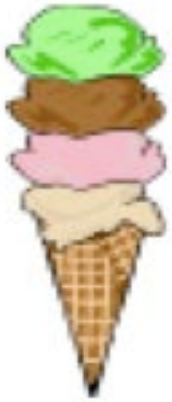

Eva ate ice cream, too. She ate 2 scoops. How many scoops were left?

4 - 2 = ☐

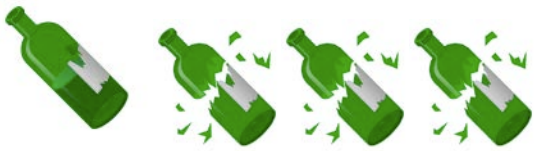

There were 4 bottles. 3 of them broke. How many bottles were left?

4 - 3 = ☐



This work is licensed under a Creative Commons Attribution-NonCommercial-ShareAlike 3.0 Unported.License

Anthony had 5 erasers in his pencil box. He dropped his pencil box, and 4 erasers fell on the floor. How many erasers are in Anthony's pencil box now? Draw the erasers, and fill in the number sentence.

5 - 4 = ☐

Tanisha had 5 grapes. She gave 3 grapes to a friend. How many grapes does Tanisha have now? Draw the grapes, and fill in the number sentence.

☐ - ☐ = ☐



This work is licensed under a Creative Commons Attribution-NonCommercial-ShareAlike 3.0 Unported License

Name _____ Date _____

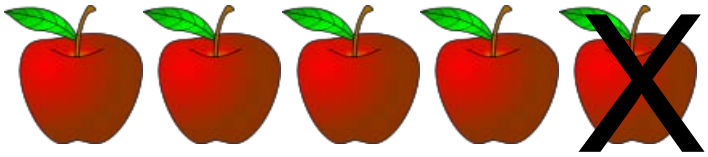

There were 5 apples. Bill ate 1. Cross out the apple he ate. How many apples were left? Fill in the boxes.

It is important that your child can both say the sentence and write the equation.

5 take away 1 is $\boxed{4}$

5 - 1 = $\boxed{4}$

---

There were 5 oranges. Pat took 2. Draw the oranges. Cross out the 2 she took. How many oranges were left? Fill in the boxes.

5 take away 2 is $\boxed{\phantom{0}}$

$\boxed{\phantom{0}}$ - $\boxed{\phantom{0}}$ = $\boxed{\phantom{0}}$



BY-NC-SA This work is licensed under a Creative Commons Attribution-NonCommercial-ShareAlike 3.0 Unported License